**1**

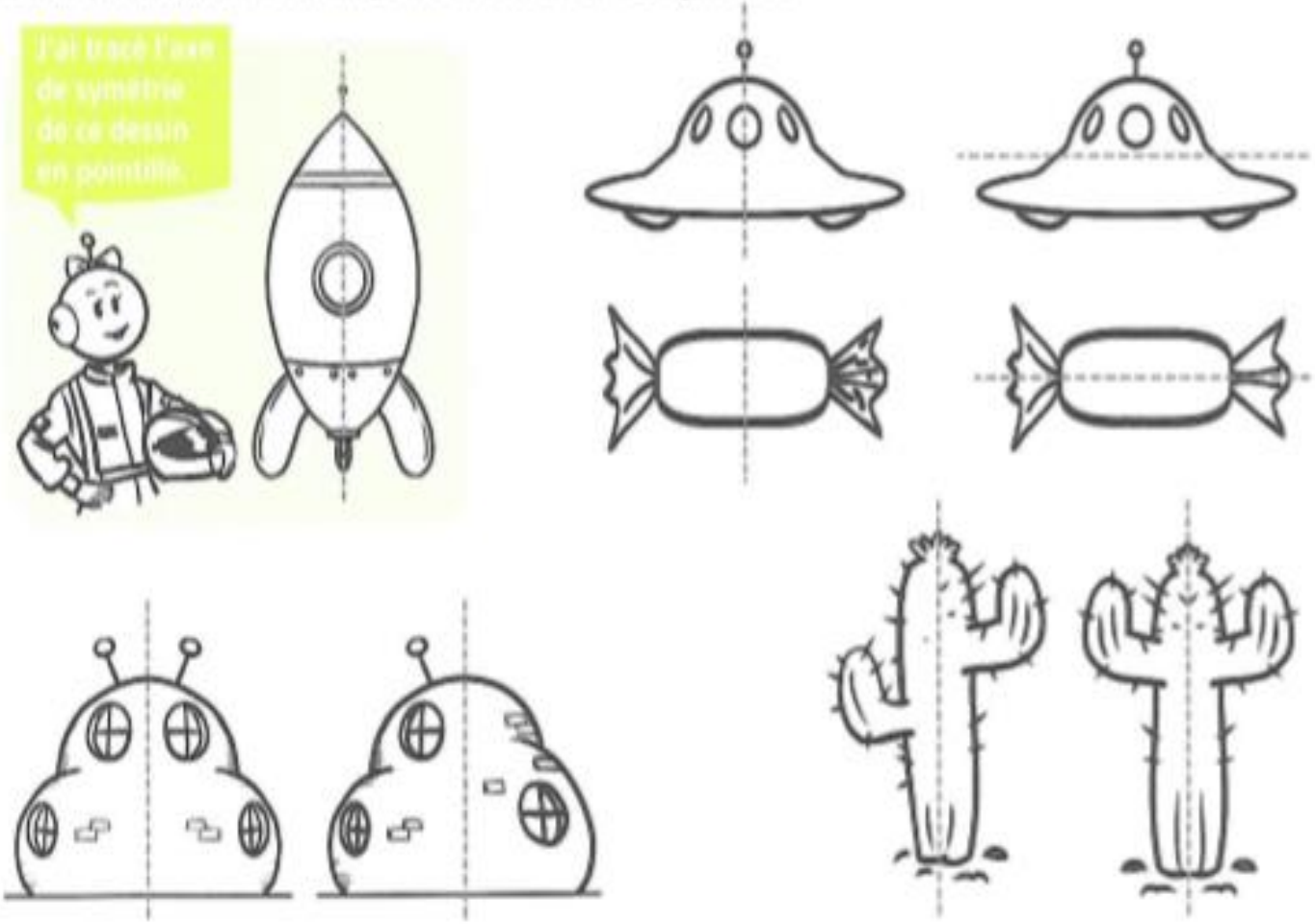

Colorie le dessin si le trait en pointillés est un axe de symétrie.

**2**

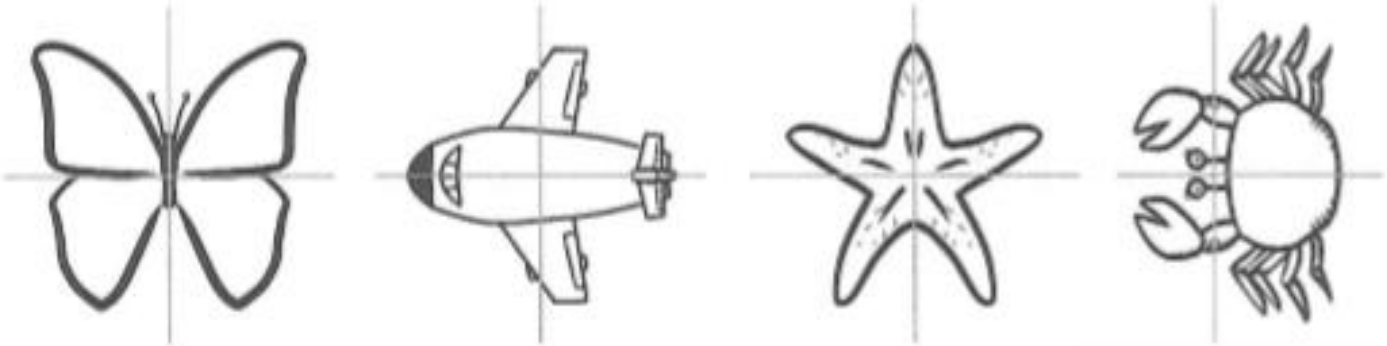

Repasse en rouge l'axe de symétrie.

**3**

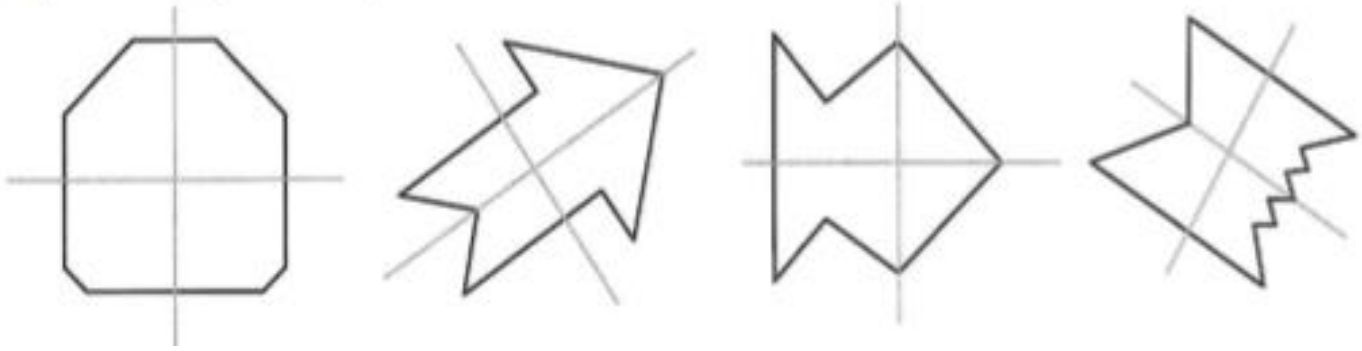

Repasse en rouge l'axe de symétrie.

**1**

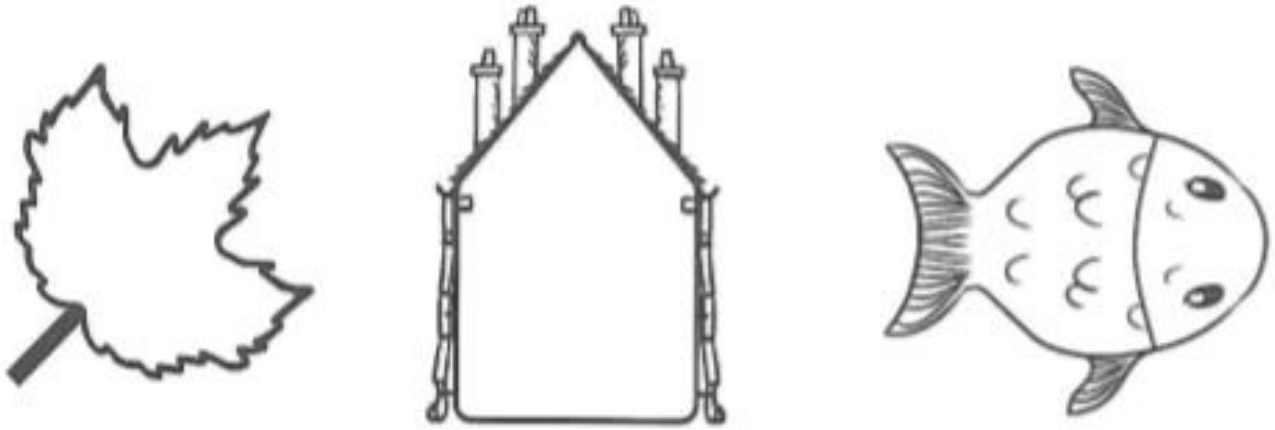

Trace en rouge l'axe de symétrie de chaque dessin.

**2**

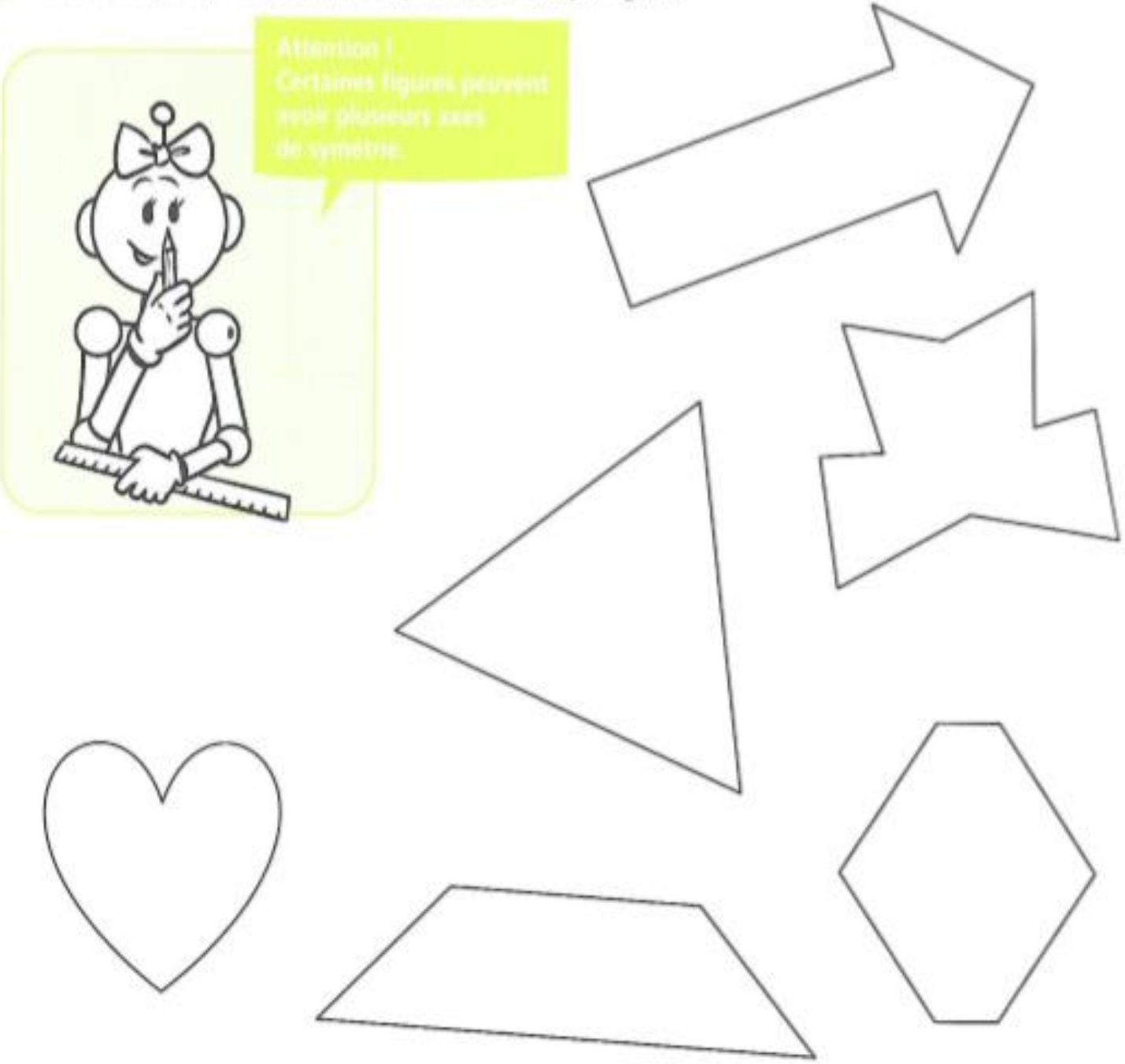

Trace en rouge le (ou les) axe(s) de symétrie de chaque figure.