1	Combien faut-il de balles ? 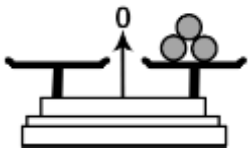	
1	3	5

2	Combien faut-il de balles ? 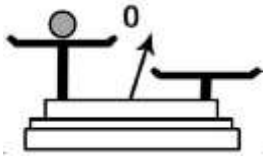	
0	1	2

3	Combien faut-il de balles ? 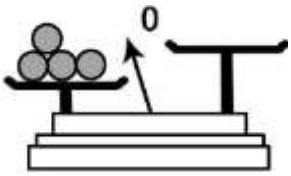	
2	4	6

4	Combien faut-il de balles ? 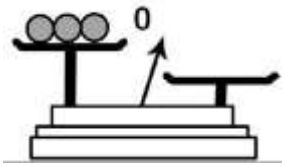	
1	3	5

5	Combien faut-il de balles ? 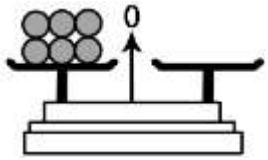	
4	6	8

6	Combien faut-il de balles ? 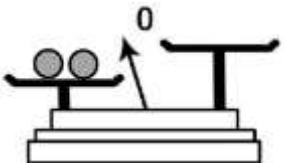	
0	2	4

7	Combien faut-il de balles ? 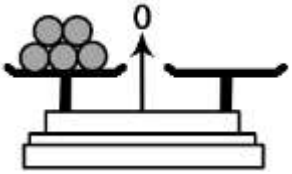	
3	5	7

8	Combien faut-il de balles ? 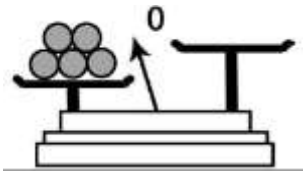	
3	5	7

9	Combien faut-il de balles ? 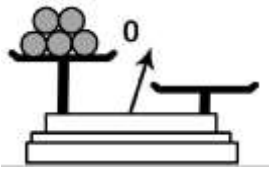	
3	5	7

10	Combien faut-il de balles ? 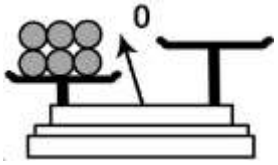	
4	6	8

11	Combien faut-il de balles ? 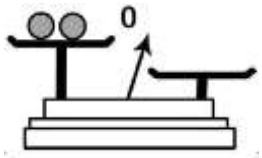	
0	2	4

12	Combien faut-il de balles ? 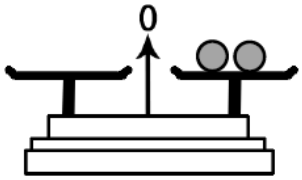	
0	2	4

13	Combien faut-il de balles ? 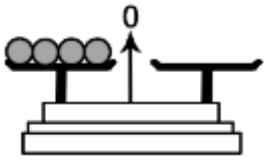	
2	4	6

14	Combien faut-il de balles ? 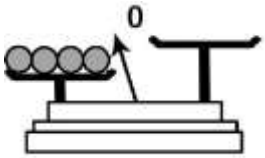	
2	4	6

15	Combien faut-il de balles ? 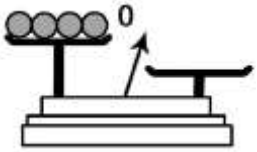	
2	4	6

16	Combien faut-il de balles ? 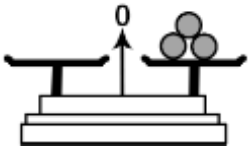	
2	3	4

17	Combien faut-il de balles ? 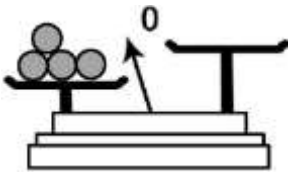	
3	4	5

18	Combien faut-il de balles ? 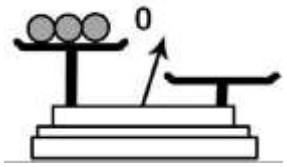	
2	3	4

19	Combien faut-il de balles ? 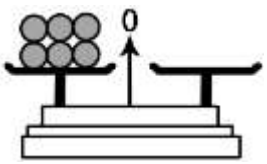	
5	6	7

20	Combien faut-il de balles ? 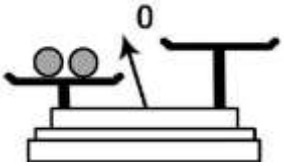	
1	2	3